2.4.2 Students go through a set of activities as preparatory to school based practice teaching and internship

8.Assessing Students learning

REGIONAL INSTITUTE OF EDUCATION
(National Council of Educational Research and Training)
BHUBANESWAR-751022
ODISHA

समन्वयक
Coordinator
आंतरिक गुणवत्ता आश्वासन प्रकोष्ठ
Internal Quality Assurance Cell
क्षेत्रीय शिक्षा संस्थान, भुवनेश्वर
Regional Institute of Education, Bhubaneswar

8. Assessing Students learning

REGIONAL INSTITUTE OF EDUCATION (NCERT), BHUBANESWAR-751022
Achievement Test
B. Ed

1. Name of the Student Teacher:

2. Roll No with(Arts) :

3. Name and Address of the School:

4. Date of Conducting Tests:

5. Achievement Test in (Subject-1/Subject-2)
   A) Construction of Test (Design/blueprint, Test Items, Scoring Key and Instructions)
   B) Administration and Interpretation of the Result

6. Identification of variation with regard to learning:

Counter signature by the Head of school with seal **Signature of the Student Teacher**

*Student

*Assessment

*Record

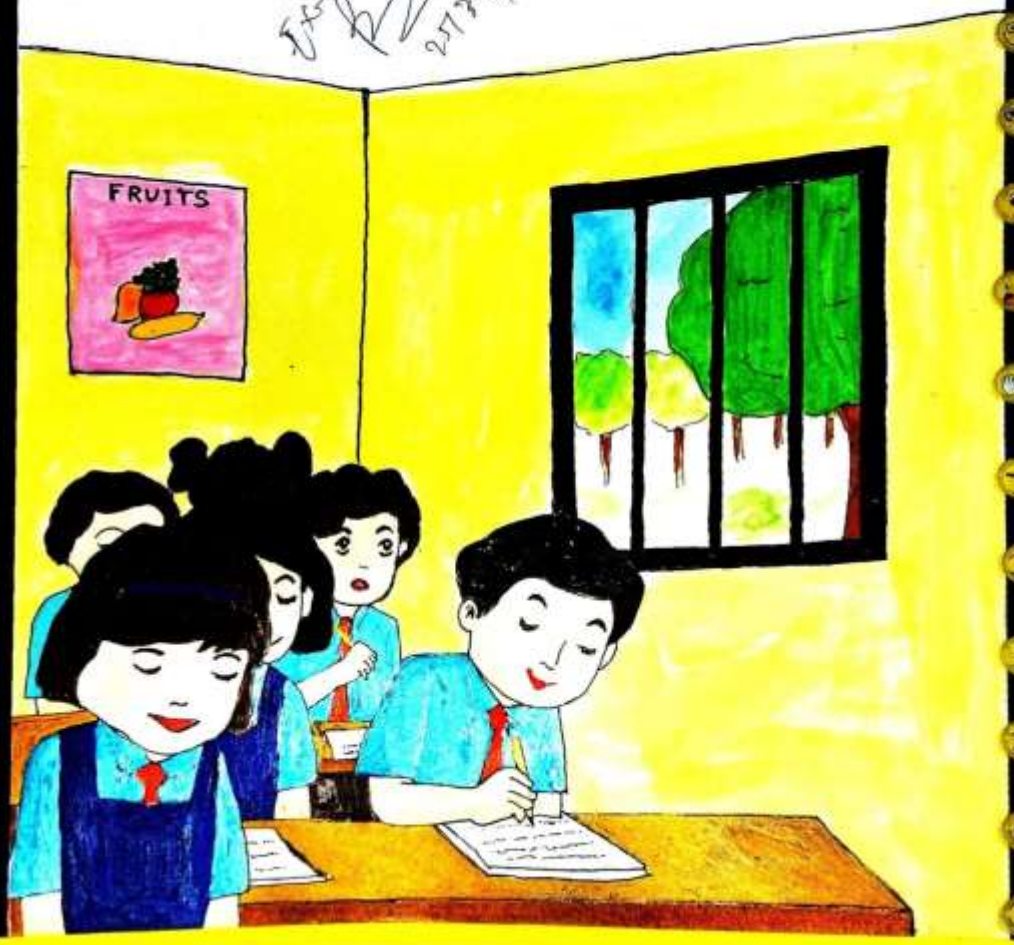

Jawahar Navodaya Vidyalaya
(Bankura)
2018-'19

Time :- 3hours M.M- 80

Instructions

A) The question paper has 30 equestion in all. All questions are compulsory.

B) Marks are indicated against each questions.

c) Questions from serial number 1 to 8 are very short answer type questions. Each question carrying one mark.

d) Questions from serial number 9 to 20 are 3 mark questions. Answer of these questions should not exceed 80 words each.

e) question from serial number 21 to 28 are 5 mark questions. Answer of this questions should not exceed 120 words.

f) Question number 29 and 30 are map question 3 mark each from History and Geography relatively. After completion, attach the map inside your answer book.

1. From where was the slave trade started by french merchants?

2. According to the Indus water treaty (1960). India can use how much percentage (%) of total water carried by Indus.

3. What is the latitude extent of India?

4. What would have happended in South Africa if the black majority had decided to take revenge on the whites for all

their oppression and exploitation?

05. In which year did the second strike begin in poland?

06. In which state of India has the highest consumption of chemical fertilizers?

07. Highlight the three laws enforced by Napolion of mondanise france?

08. Who were soviets? Describes their roles in the revolution.

OR

Describe the impacts of economic crisis of 1923 on Germany.

09. Analyse the economic condition of Russia before 1905.

OR

How were women perceived in Nazi Germany? Explain

10. Name one east flowing and west flowing peninsular river. Explain any two points of distinction between them.

11. Highlight any three points of significance of geographical location of India.

12. Distinguish between folding and faulting.

13. Suggest any three measures to check river pollution.

14. What are the values embedded in the preamble of the India constitution?

15. what do you understand by the "broader meaning of democracy"?

16. 'Employment structure is characterised by self-employment in the primary sector". Explain the statement.

17. Describe the condition of the farm lobourers.

18. Describe the conditions of France before the french revolution.

19. Explain any five steps taken by the Bolsheviks to make Russia a socilist society.

OR

How was Nazi propanganda successfully in creating hard for Jews? Explain.

20. "India has a strategic importance of central location in entire Asia". Support this statement with five argument.

21. Why do we need a constitution? Describe any three main functions of the constitution.

22. what shortcommings do you see in the democratic system in India? list any five.

23. why is human capital considerd suppirior to other resources like land and physical capital? Name the factors that affect the quality of popullation. Explain how these factors help in human capital formation?

24. " when the skilled manpower is not physically fit for work, there will be loss of national producti-vity and bring the situation of global burden of dicase". In the light of statesment, explain the role of health in human capital formation.

25. Explain any five efforts which can be made to increase non-farming production activities in vill-ages.

26.

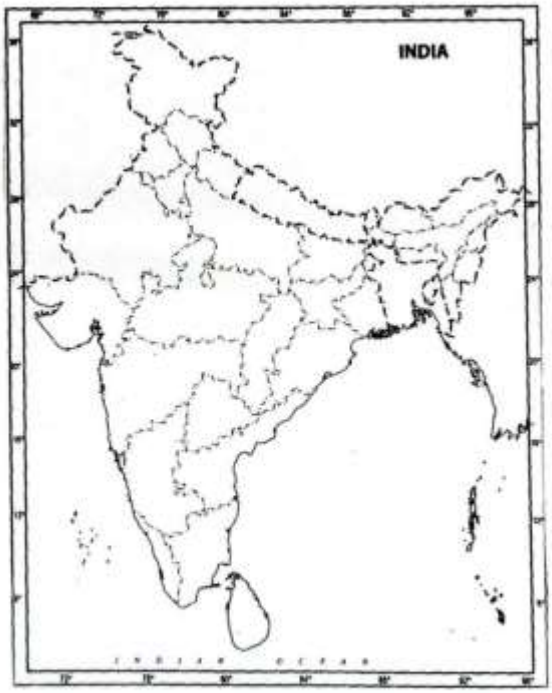

on the given political outline map of India, locate and label the following with appropiate symbols:-

i) State having maximum common baundries with Bangladesh

ii) Anaimudi hill.

iii) chilka lake.

DESIGN OF QUESTION PAPER 2018-19

CLASS - IX

TIME - 3 HOURS SUBJECT - SOCIAL SCIENCE MARKS - 80

S. No.	Typology of Questions	Very short Answer (VSA) (1 mark)	Short Answer-II (SA) (3 marks)	Long Answer (LA) (5 marks)	Total Marks	% weightage
01.	Remembering:-(Knowledge based simple recall questions, to know specific facts, terms concepts, principles, or theories, identify, define or recite information).	1	2	2	17	20%
02.	Understanding:-(comprehension to be familiar with meaning and to understand conceptually, interpret, compare, contrast, explain, paraphrase or interpret information).	2	1	1	10	17%
03.	Application:-(use abstract information to concrete situation, to apply knowledge to new situation, use given content to interpret a situation provide an example or solve a problem).	1	3	2	20	26%
04.	High order thinking skill:-(classify compare, contrast or differentiate between different pieces of information organise and integrate unique pieces of information from a variety of sources).	2	2	2	18	20%
05.	Creating, Evaluation and multi creating evolution and multi disciplinary:-(generation of new ideas product or ways of viewing things. Appraise, Judge, and justify the value or worth of a decision or outcomes or to predict outcomes based on values).	–	3*	–	9	10%
06.	MAP	–	2	—	6	7%
	TOTAL	6×1=6	13×3=39	7×5=35	80	100%

* one question of 3 marks will be included to asses the values of inherent in the texts.

29)

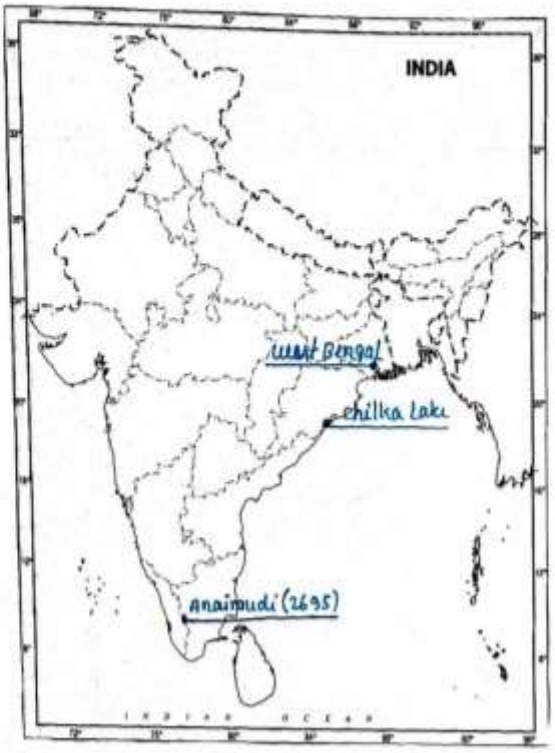

Jawahar Navodaya Vidyalaya, Bankura

Periodic Written Test → 1

Session :- 2018-19

Class → IX

Full marks → 80

Subject → Social Science

SL·NO	LEARNER'S NAME	OBTAIN MARKS
01	PRANATI PRATIHAR	53
02	SUBHAJIT BISWAS	69
03	TINA MUKHRJEE	35
04	GANESH MAHATA	42
05	ARNAB CHAKRABORTY	66
06	RANA PAL	ABSENT
07	RIYAN KAIBARTA	58
08	ANIMESH MONDAL	31
09	SHANKHADIP MONDAL	56
10	AMITESH SIKDAR	35
11	TANIYA DAS	46
12	SHIPRA KHANRA	45
13	SWAGATA LOHAR	45
14	GOUTAMI CHATERJEE	43
15	AKASH BAURI	42
16	AGNIK DEY	70
17	SUSMITA KHAN	38
18	SAGEN BESRA	19
19	SUDIP GORAI	00
20	SUDIPA BAURI	27
21	NEHA KUMARI	35
22	ALOK KUMAR	58
23	SAKSHI SHARMA	48
24	VIKASH KUMAR	54
25	PRANJAL KUMAR	58
26	SURBHI SHARMA	51
27	PANKAJ KUMAR	50
28	RANDHIR KUMAR	53
29	SWEETY KUMARI	50
30	PRIYA KUMARI	56
31	ADITI KUMARI	30
32	CHANDAN KUMAR	30
33	BALMIKI KUMAR	48
34	VISHAL KUMAR TELI	56
35	RAMESH ANANT ROUSHAN	69
36	NAVNEET KUMAR	66
37	PRIYANKA KUMARI	30
38	SACHIN KUMAR	51
39	VISHAL KUMAR	51
40	VIVEK KACHHAP	59
41	KHUSHI KUMARI	48
42	UPENDRA ORAON	30
43	ANUJ KUMAR	32
44	SUBODH KUMAR	42
		SUB. AVE. → 45·91

Signature student teacher

Exam I/c

Signature of Principal

Principal
Jawahar Navodaya Vidyalaya
Kalpathar, Bankura (W.B.)

Signature of Menton Teacher